Name _____ Date _____

Independent Practice 2: Counting number of objects

A. Circle the number of objects.

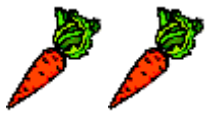 2 3 4 5 6	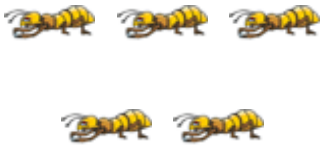 3 4 5 6 7
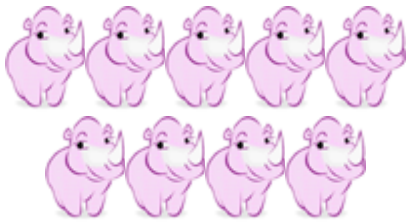 5 6 7 8 9	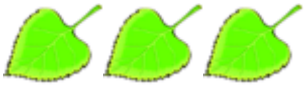 0 1 2 3 4

B. Match the objects to the numbers.

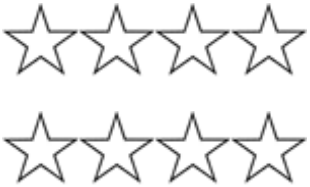

10

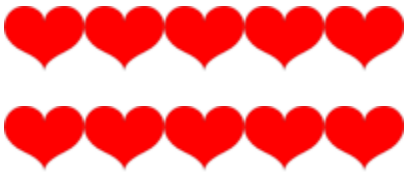

8

© Math Worksheet Center