Name _____ Date _____

Independent Practice 2: Visual Fractions

Write how much of each figure is shaded.					
1	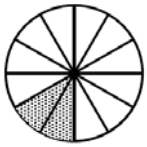		2	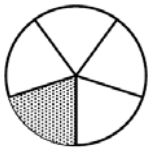	
3	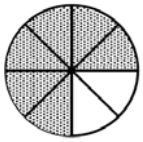		4	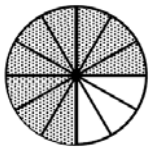	
5	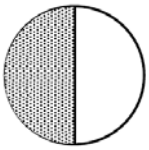		6	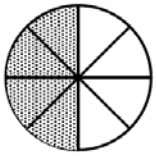	
Write the improper fraction for each figure.					
7	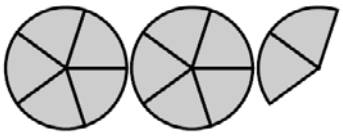		8	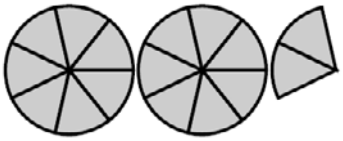	
9	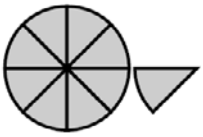		10	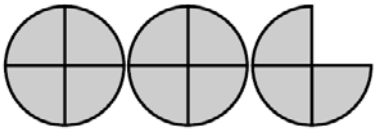	
11	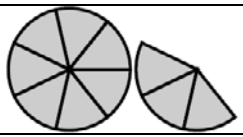		12	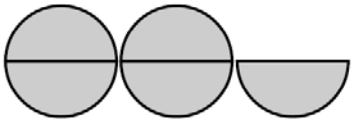	
Shade the blocks of each shape according to the fraction given.					
13	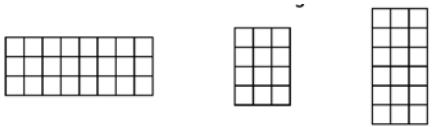 4/6		14	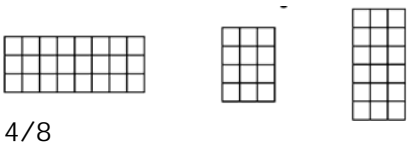 4/8	
15	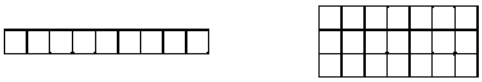 2/6		16	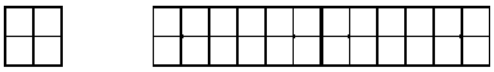 6/8	
Write how much of each line is shaded.					
17	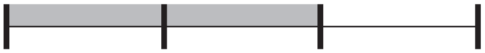		18	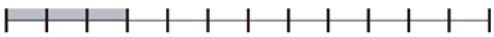	
19	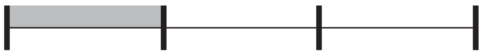		20	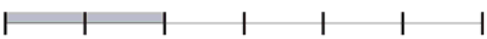	

© Math Worksheet Center