Name _____ Date _____

Quiz: Transformation - Identify Line Reflection

Is this reflection?

1 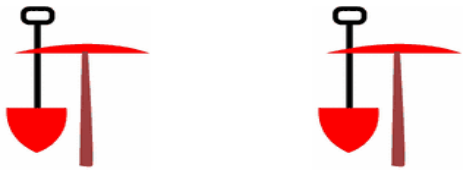

2 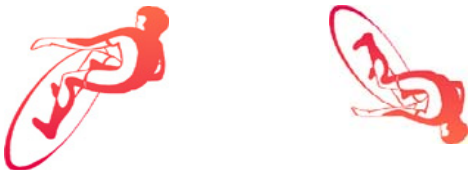

3 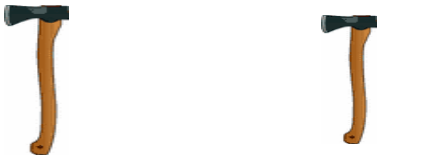

4 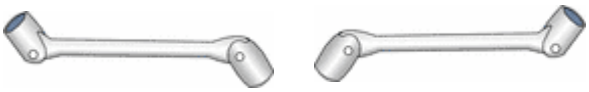

5 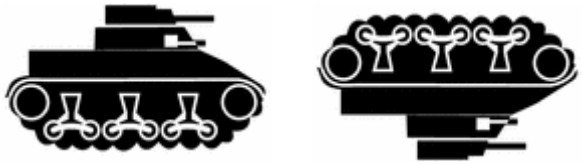

6 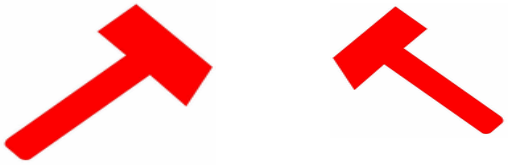

7 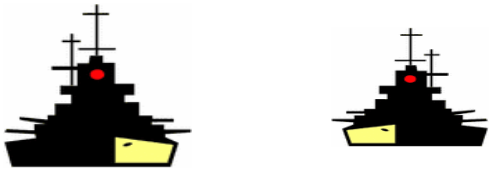

8 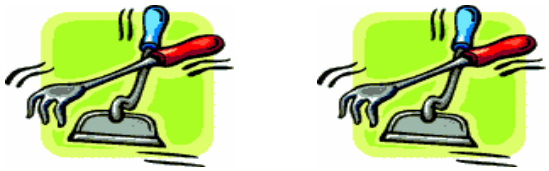

9 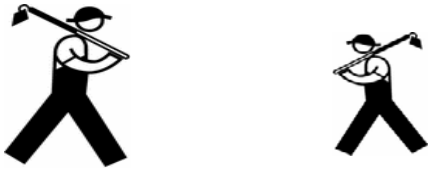

10 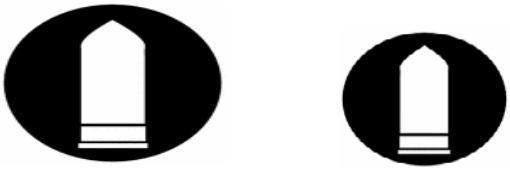

Circle # Correct	0	1	2	3	4	5	6	7	8	9	10
Percentage Score	0%	10%	20%	30%	40%	50%	60%	70%	80%	90%	100%

© Math Worksheet Center