Name _____ Date _____

Quiz: Rotational Symmetry

Write the order of rotational symmetry.

1	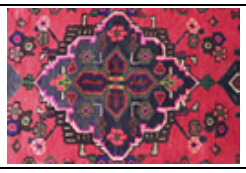		2	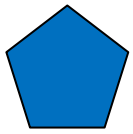	
3	N		4	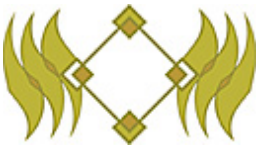	
5	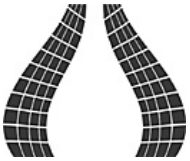		6	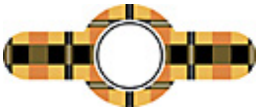	
7	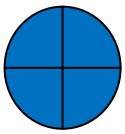		8	E	
9	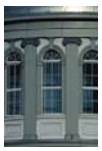		10	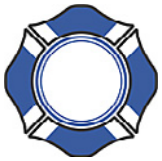	

Circle # Correct	0	1	2	3	4	5	6	7	8	9	10
Percentage Score	0%	10%	20%	30%	40%	50%	60%	70%	80%	90%	100%

© Math Worksheet Center