Name _____ Date _____

Independent Practice 2: Reading Ruler (Inches)

Read the ruler and write the length of the red line.

1. 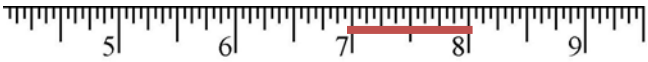	2. 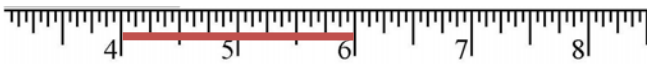
3. 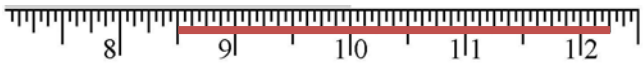	4. 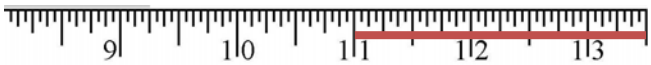
5. 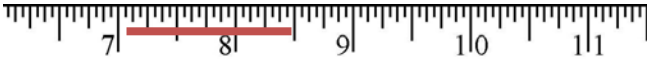	6. 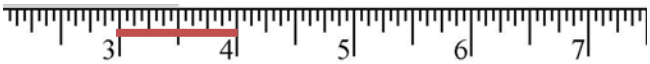
7. 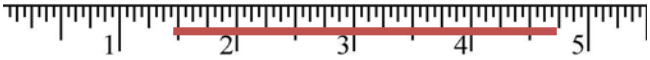	8. 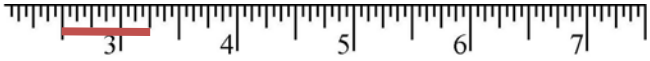
9. 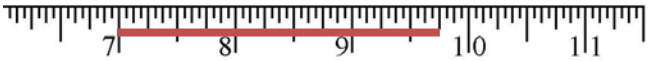	10. 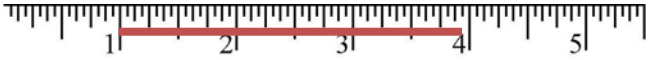

© Math Worksheet Center