Name _____ Date _____

Homework: Learning Shapes

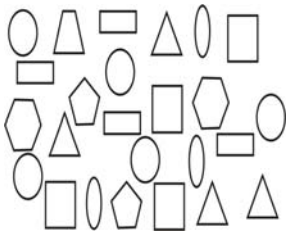

How many shapes are shown in left side?
Solve: Count the number of shapes

Answer:

Circles - 5, Trapezoids - 1, Rectangles - 4, Triangles - 4, Squares - 4, Hexagons - 2, Pentagons 2, Ovals - 3

Draw a line from each shape to its name				Shapes and their properties		
				Shapes		Corners
1		A	Rhombus	7	Square	
2		B	Oval	8	Circle	
3		C	Hexagon	9	Hexagon	
4		D	Trapezoid	10	Rectangle	
5		E	Kite	11	Pentagon	
6		F	Square	12	Oval	

© Math Worksheet Center